Iceland

Student Fieldwork Activity Book

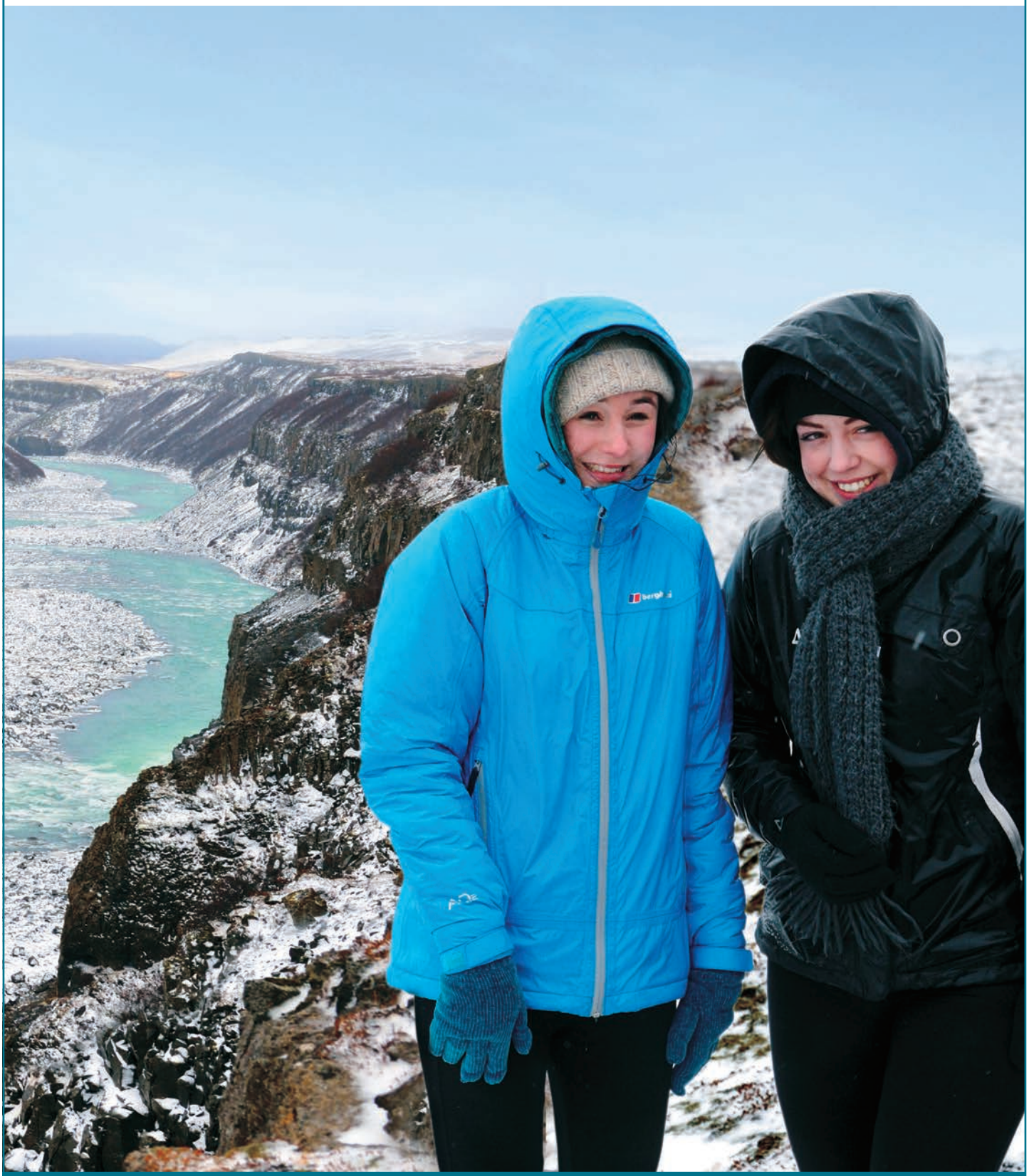

nst the experience shows

Iceland

Contents

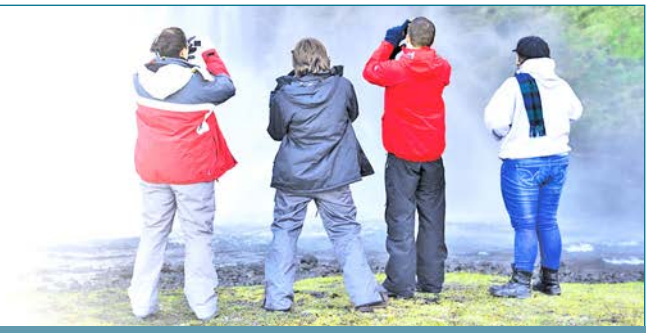

3 Iceland Map

4 Student Kit List

5-11 Þingvellir National Park
- Task 1
- Task 2
- Task 3

12-14 Geysir Center
- Task 1
- Task 2

15-17 Nesjavellir
- Task 1
- Task 2

18-20 Gullfoss
- Task 1
- Task 2

21-22 Þórsmörk
- Task 1

23-26 Seljalandsfoss and Skógafoss
- Task 1

27-33 Dyrhólaey Coast
- Task 1
- Task 2
- Task 3
- Task 4

34-36 Sólheimajökull
- Task 1

37-39 Skaftafellsjökull
- Task 1

40-42 Svartifoss
- Task 1

43-44 Jökulsárlón
- Task 1

Student images throughout this Educational Resource Pack, courtesy of Culcheth High School

Iceland

Geysir Center

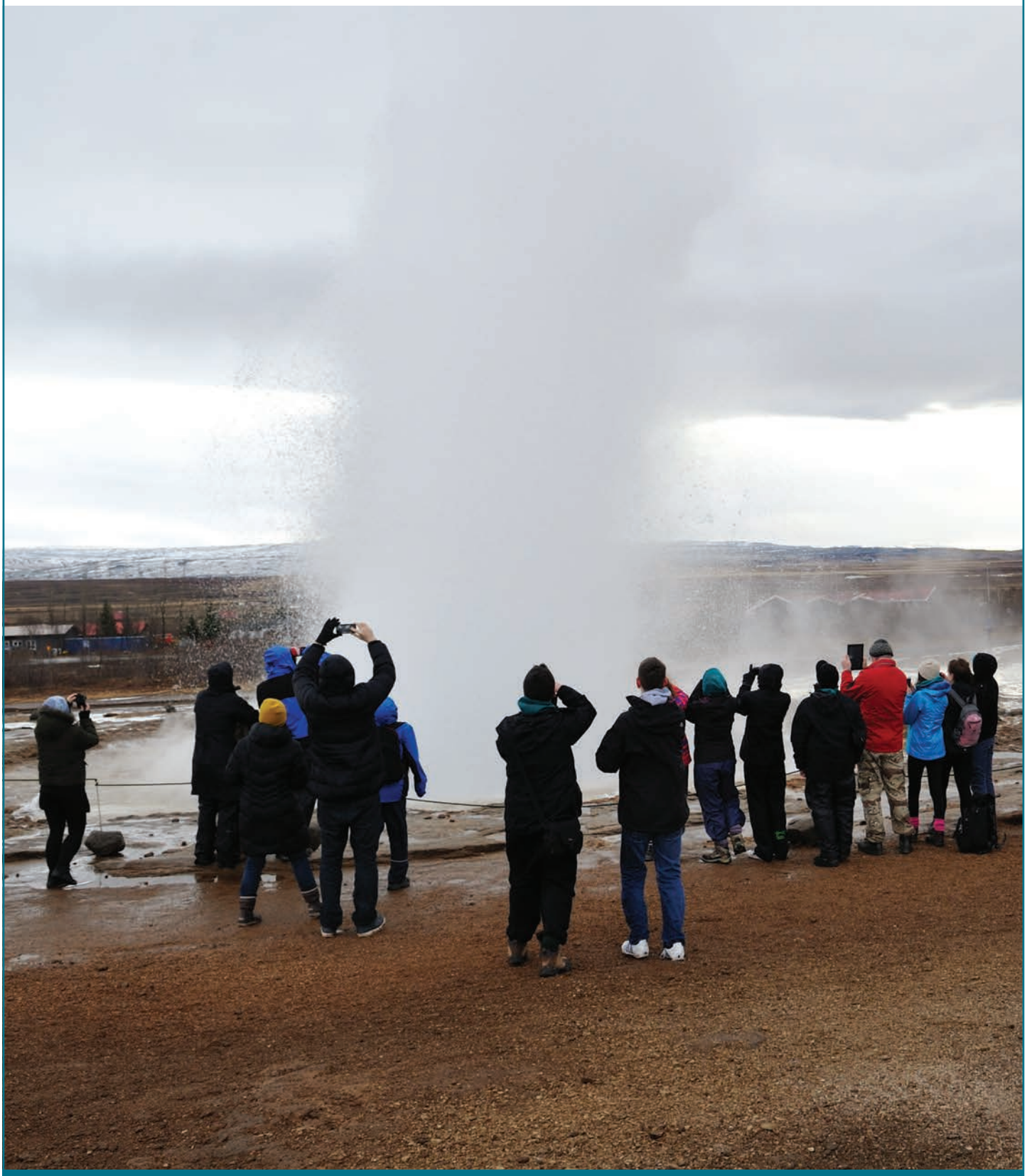

Iceland

Geysir Center

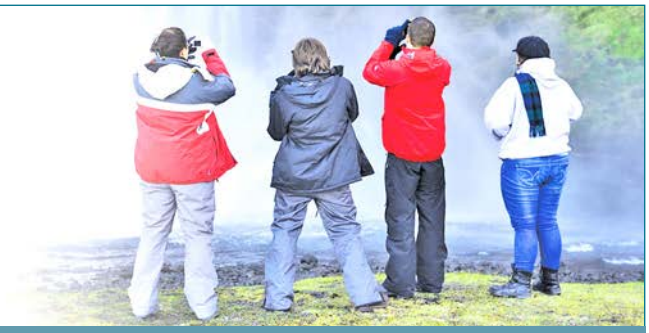

Task 1:

Complete the following questions and tasks.

1. What is responsible for the amazing colour variations in geothermal hot springs and pools?

_____

_____

_____

_____

2. For three geysirs of your choice, give the following information:

Geysir name: _____

Translation: _____

Reason for this name: _____

Geysir name: _____

Translation: _____

Reason for this name: _____

Geysir name: _____

Translation: _____

Reason for this name: _____

Iceland

Geysir Center

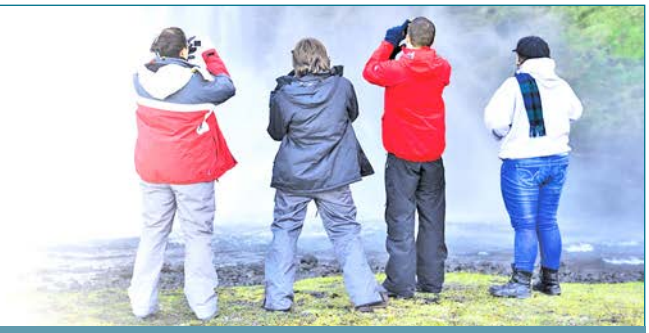

Task 2:

1. How high do the eruptions of Strokkur reach?

_____

2.

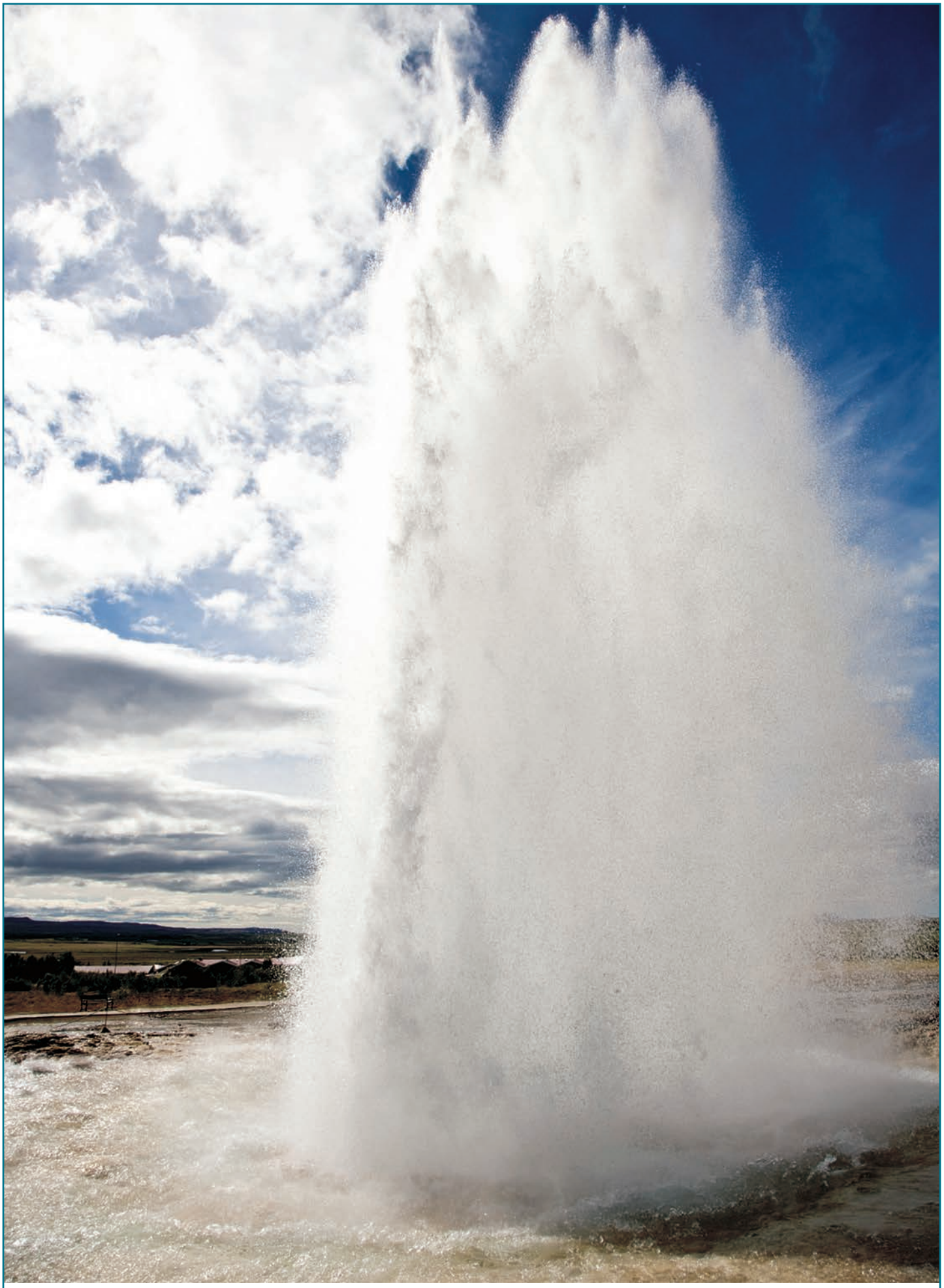

Draw and label 4 diagrams to explain the process of a geysir eruption:

nst the experience shows

Iceland

Teacher Fieldwork Resource Pack

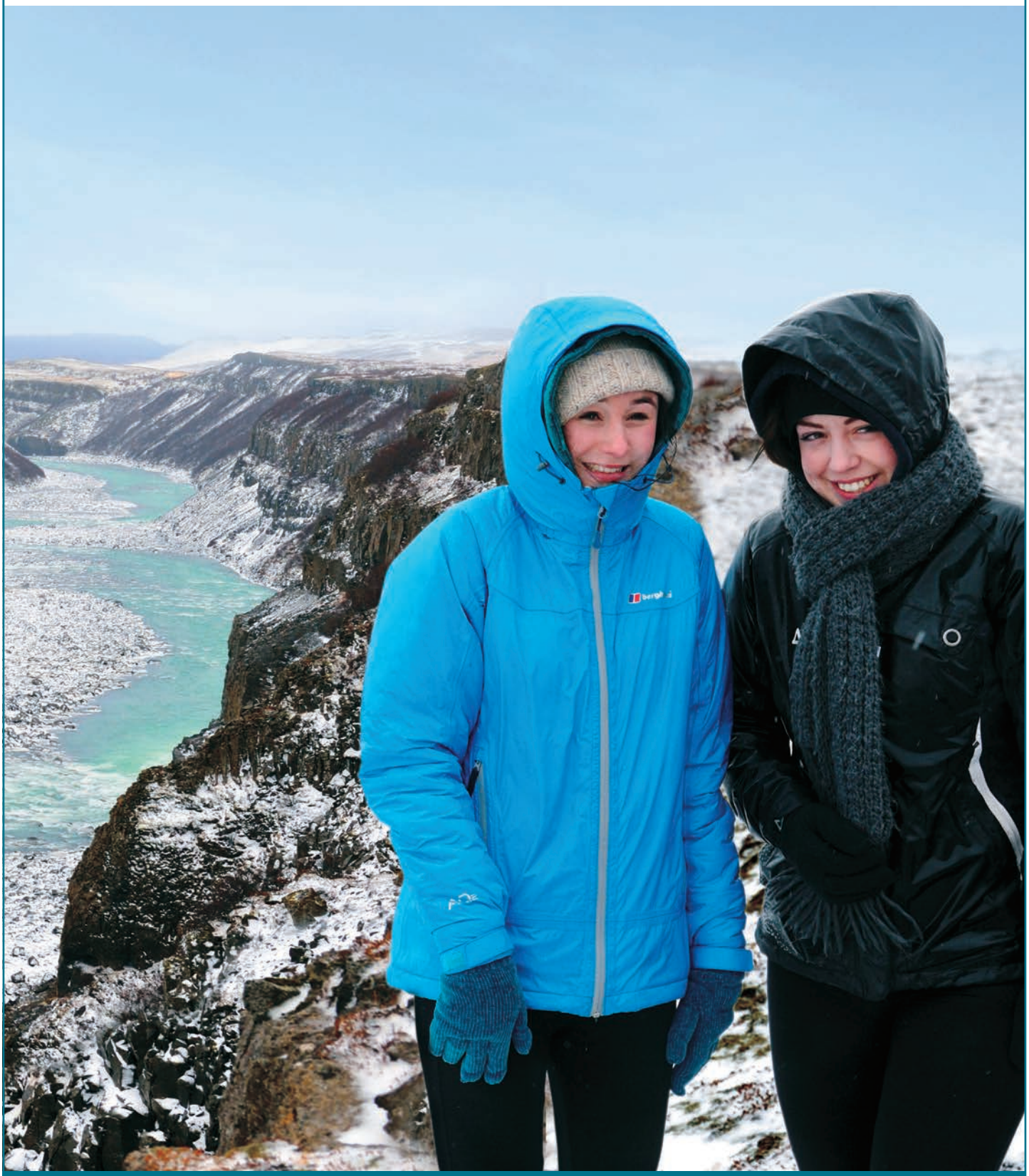

nst the experience shows

Iceland

Contents

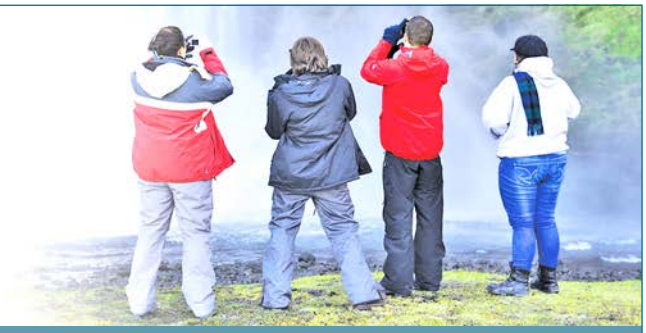

3 Iceland Map

4 Risk Guidance

5-7 Activity Overview

8 Student Kit List

9 The Accompanying Booklet

10-11 The Blue Lagoon
Information

12-13 Reykjavik
Information

14-18 Þingvellir National Park
Information
Student Activities

19-22 Geysir Center
Information
Student Activities

23-26 Nesjavellir
Information
Student Activities

27-30 Gullfoss
Information
Student Activities

31-33 Þórsmörk
Information
Student Activities

34-37 Seljalandsfoss and Skógafoss
Information
Student Activities

38-43 Dyrhólaey Coast
Information
Student Activities

44-46 Sólheimajökull
Information
Student Activities

47-49 Skaftafellsjökull
Information
Student Activities

50-52 Svartifoss
Information
Student Activities

53-55 Jökulsárlón
Information
Student Activities

Student images throughout this Educational Resource Pack, courtesy of Culcheth High School

Iceland

Gullfoss

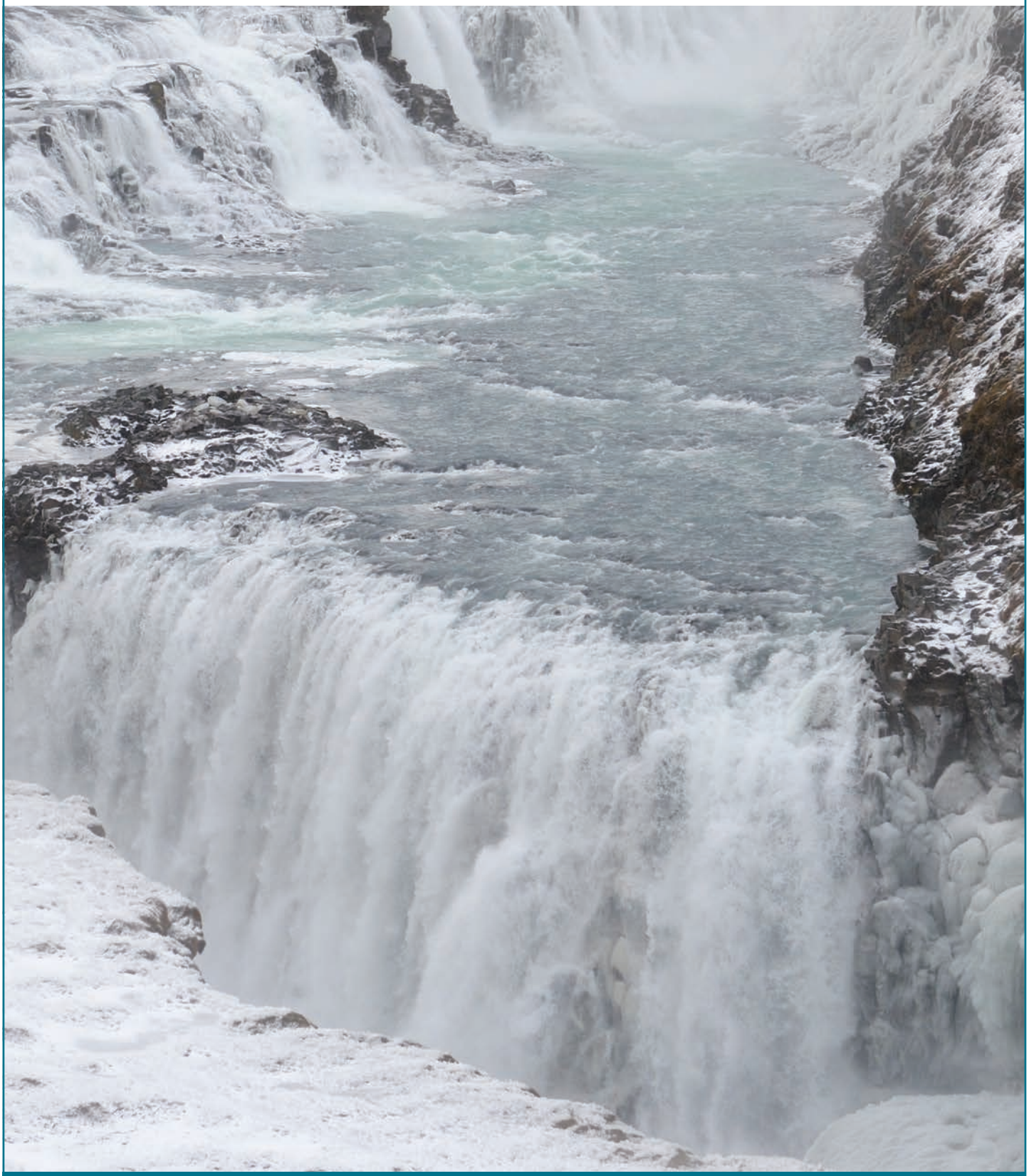

Iceland

Gullfoss

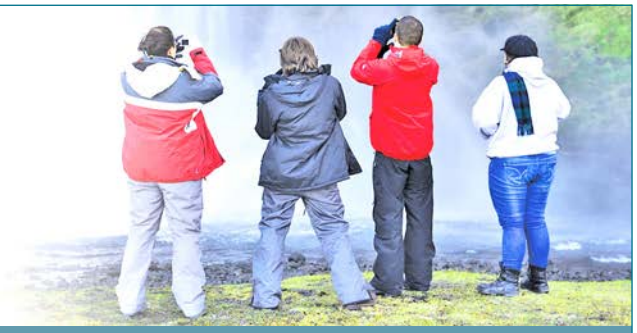

The Golden Waterfall

Gullfoss is known as the Golden Waterfall. The falls are created from the power of the Hvítá river. The waters are a combination of the glacial meltwater from the Langjökull and Hofsjökull icecaps and rainwaters from the interior. Hvítá means 'White River' and the milky colour of the water is derived from glacial rock flour dissolved in the flow.

The waterfall is a result of isostatic uplift. The rise in the land after the ice age caused the river to readjust to a new base level. With increased erosional action, Hvítá cut down into its old profile and began to flow across a fault. Exposure of this weakness allowed the river to erode further and resulted in Gullfoss.

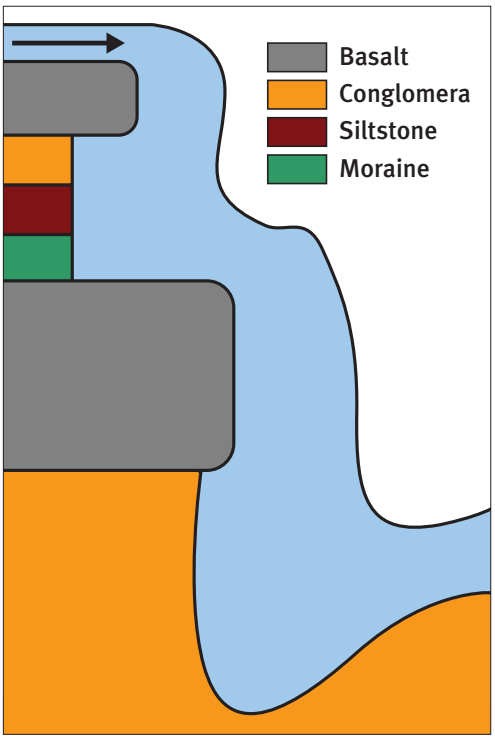

The waterfall is 32m high and tumbles down a double cascade before entering the gorge which is 70 metres deep and 2.5 kilometres long. The rock structure at Gullfoss is outlined in the adjacent diagram.

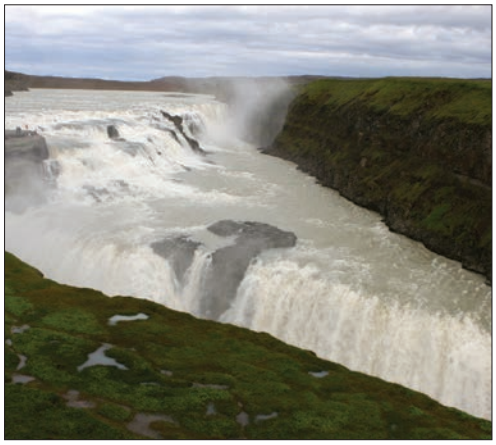

The old floodplains of the Hvítá can be seen when looking down towards the gorge. The fault line is evident from the gorge axis.

The glacial event known as a jökulhlaup, a glacial outburst, is the main cause of increased discharge from Hvítá. Volcanic activity beneath the icecaps melts the overlying ice. Eventually sub-glacial channels are formed to release this meltwater into the fluvial system. Average discharge is 100-180m^3/second.

The falls were saved from commercial exploitation by the actions of Sigríður Tómasdóttir and her father Tómas Tómasson. With HEP development in private hands Sigríður threatened to throw herself off the falls. The government then bought the falls.

Notes

Iceland

Gullfoss

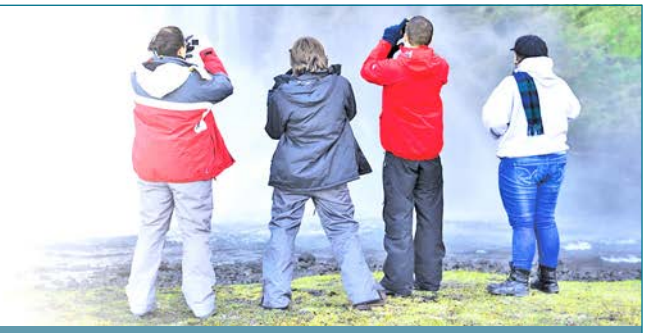

Student Activities

Task 1

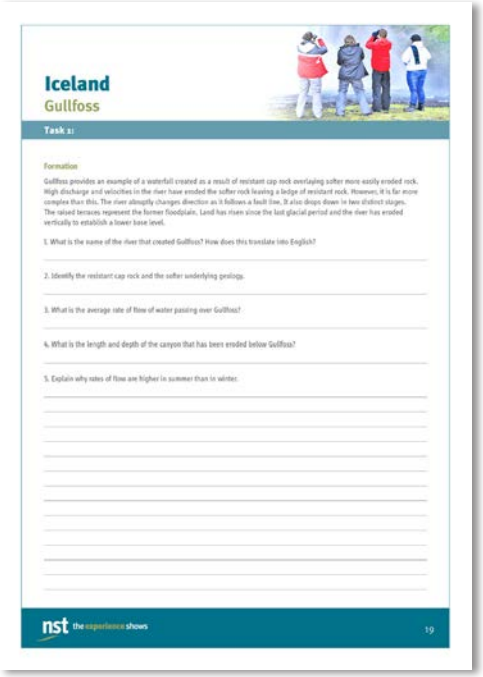

asks students to look at the formation of the waterfall.
This activity can start conversations regarding theory and reality of annotating and recognising geological features.

Iceland
Gullfoss

Task 1:

Formation

Gullfoss provides an example of a waterfall created as a result of resistant cap rock overlaying softer more easily eroded rock. High discharge and velocities in the river have eroded the softer rock leaving a ledge of resistant rock. However, it is far more complex than this. The river abruptly changes direction as it follows a fault line. It also drops down in two distinct stages. The raised terraces represent the former floodplain. Land has risen since the last glacial period and the river has eroded vertically to establish a lower base level.

1. What is the name of the river that created Gullfoss? How does this translate into English?

2. Identify the resistant cap rock and the softer underlying geology.

3. What is the average rate of flow of water passing over Gullfoss?

4. What is the length and depth of the canyon that has been eroded below Gullfoss?

5. Explain why rates of flow are higher in summer than in winter.

nst the experience shows 19

Notes

Iceland

Gullfoss

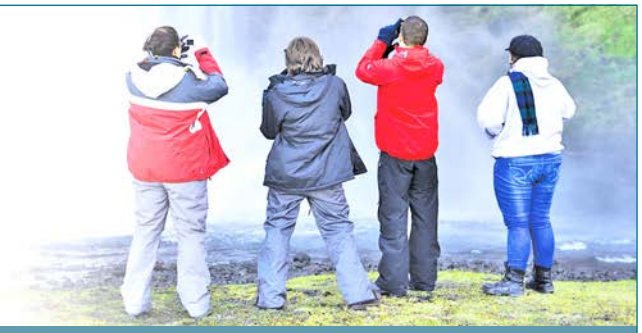

Student Activities

Task 2 asks students to match labels to the correct positions on the waterfall image.
This activity can start conversations regarding theory and reality of annotating and recognising geological features.

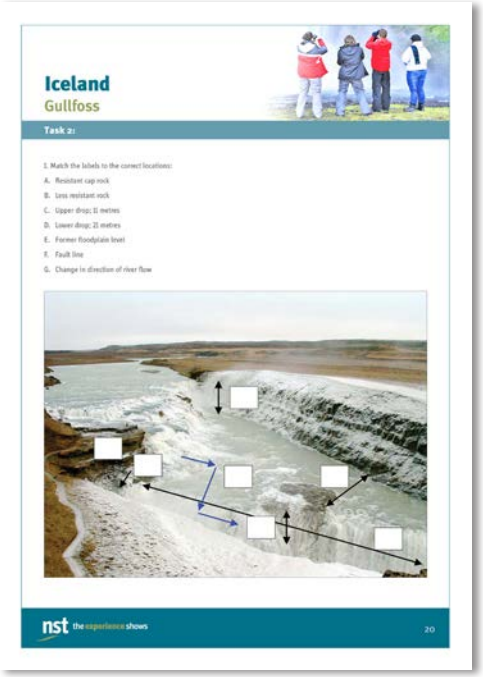

Iceland
Gullfoss

Task 2:

1.

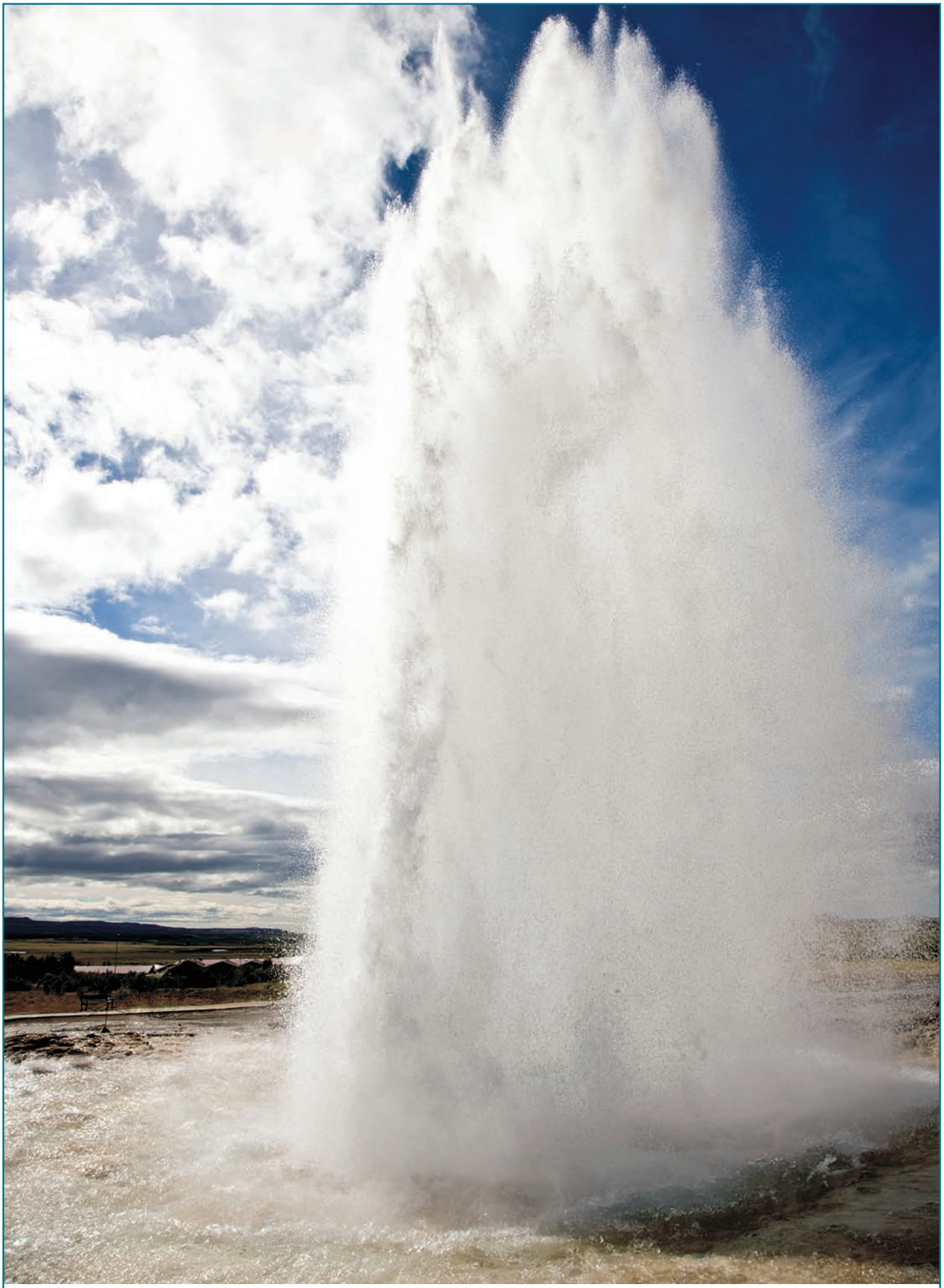

Match the labels to the correct locations:
A. Resistant cap rock
B. Less resistant rock
C. Upper drop; 11 metres
D. Lower drop; 21 metres
E. Former floodplain level
F. Fault line
G. Change in direction of river flow

nst the experience shows 20

Notes

nst the experience shows

nstgroup.co.uk

ABTA
ABTA No.V0550
IATA
ACCREDITED AGENT